Name or ID: _____

Module 1: Practice Sheet 3

Version of February 9, 2017

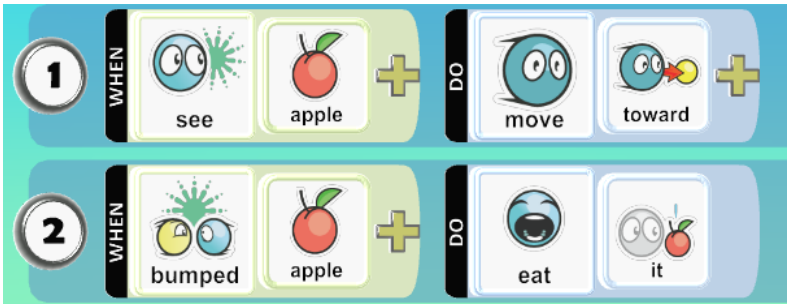

Here are the rules for eating apples:

1. With these rules, the kodu will always go to the apple that is (circle your answer):

   (a) the biggest (b) the closest

   (c) in front of it (d) the prettiest

2.

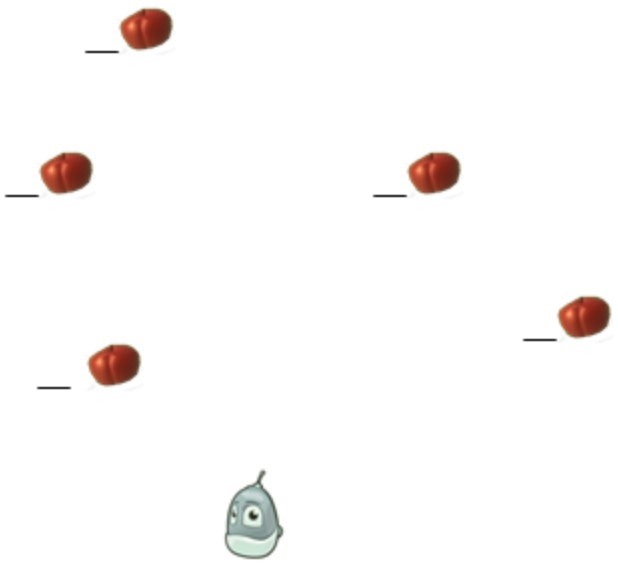

Here is a map showing the kodu and five apples. **Draw the path the kodu will take** to eat all the apples. Start by drawing a line from the kodu to the first apple, then extend the line to the next apple, and so on.

3. **Now write the numbers 1 through 5** next to the apples to show the order in which they are eaten.

Draw an arrow from the kodu to the thing it will go to first, according to the rule shown and the First Law.

4.

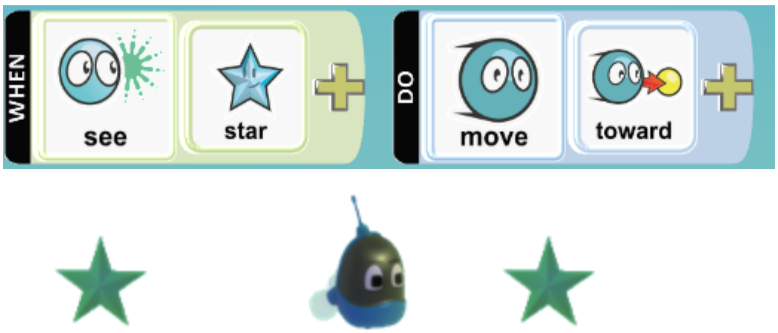

5.

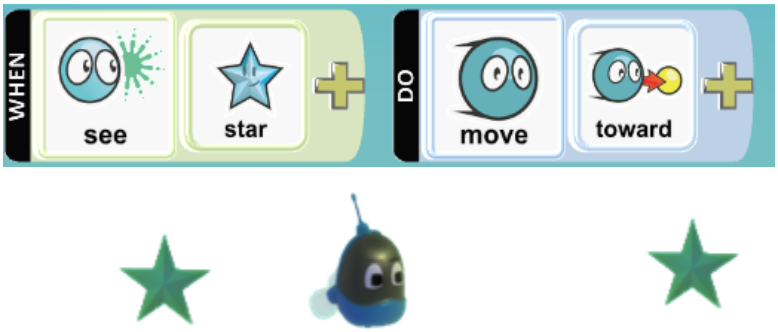

6.

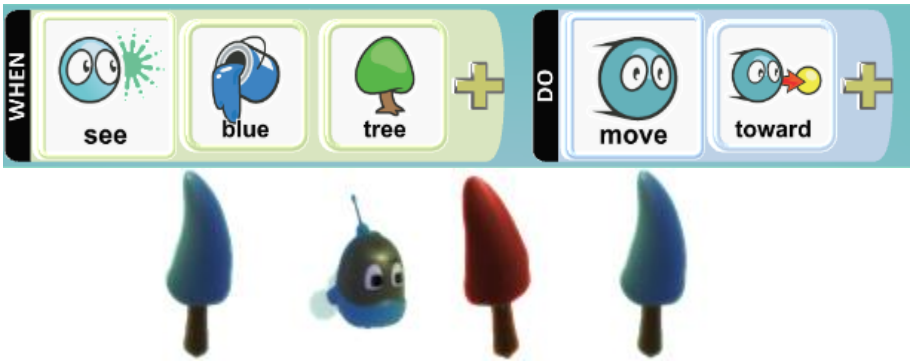

7.

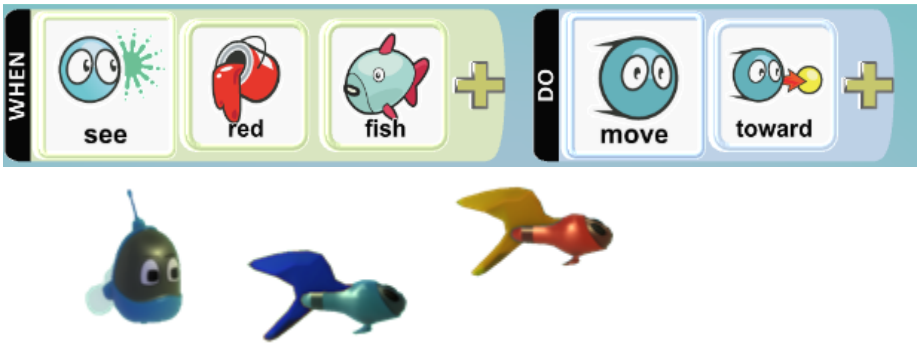