Name: _____

Module 1: Worksheet 4

Version of June 7, 2016

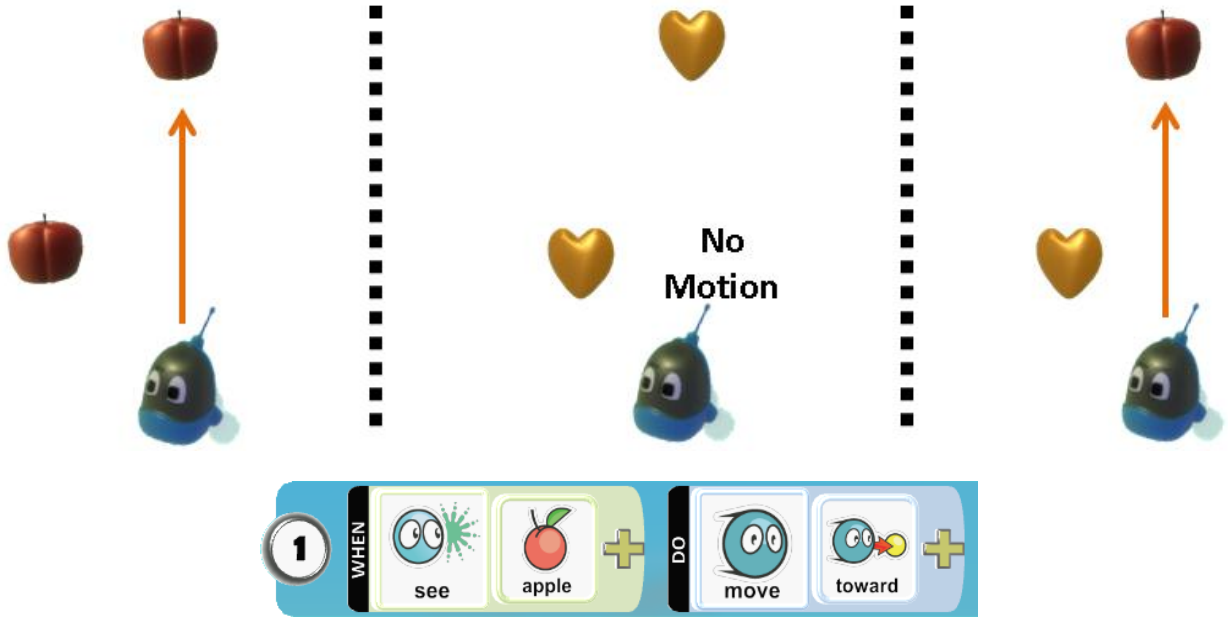

1.

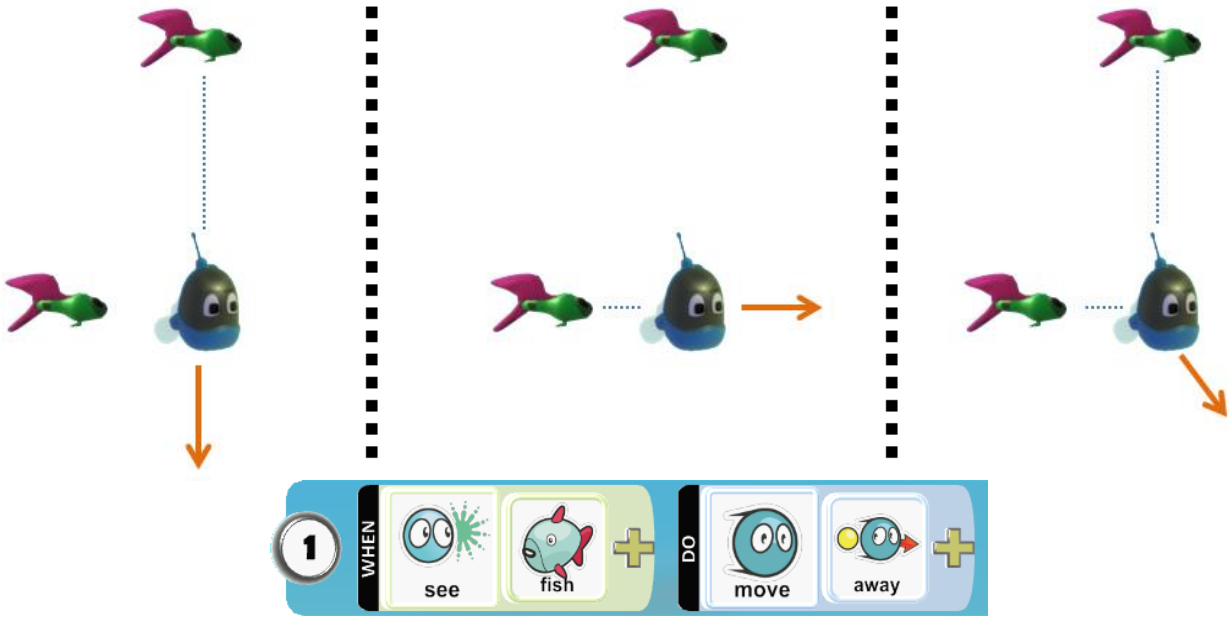

One of the kodus above is violating the First Law of Kodu. Which one is it? Circle the violating kodu.

2.

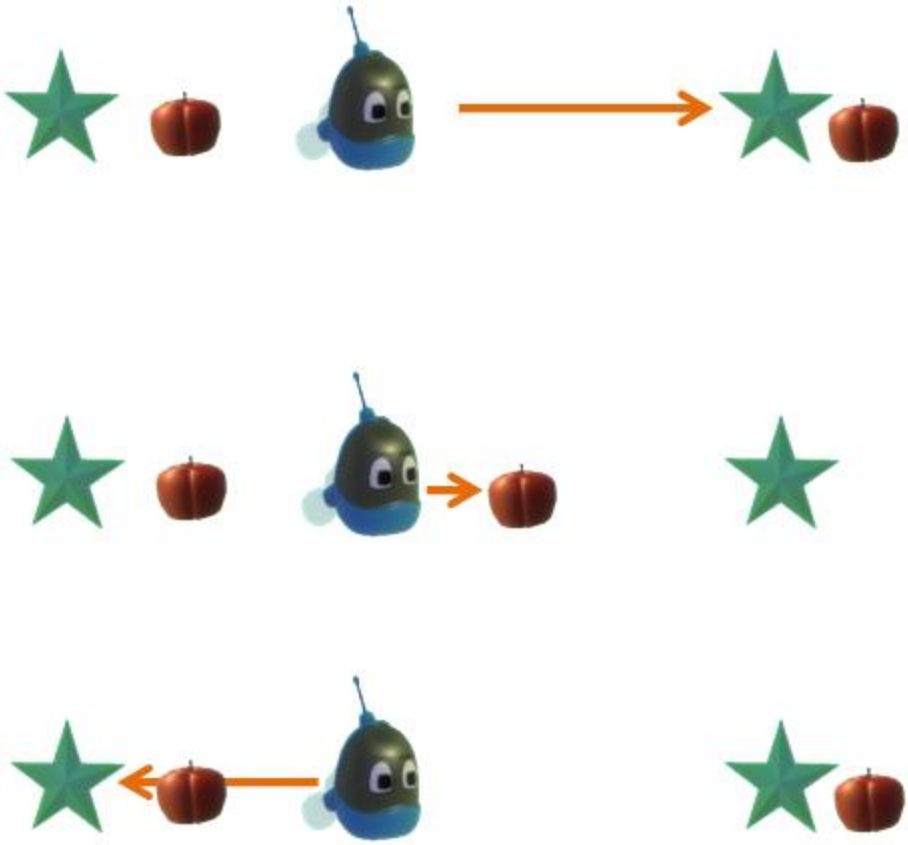

One of the kodus above is obeying the First Law of Kodu. Which one is it? Circle the obeying kodu.

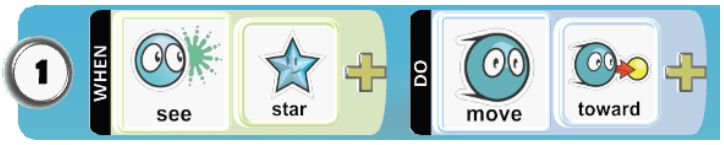

3. One of the kodus above is <u>obeying</u> the First Law of Kodu. Which one is it? Circle the <u>obeying</u> kodu.